GOOD YEAR BOOKS

Sample Pages

Sample pages from this product are provided for evaluation purposes. The entire product is available for purchase at www.socialstudies.com or www.goodyearbooks.com

To browse eBook titles, visit
http://www.goodyearbooks.com/ebooks.html

To learn more about eBooks, visit our help page at
http://www.goodyearbooks.com/ebookshelp.html

For questions, please e-mail access@goodyearbooks.com

Free E-mail Newsletter—Sign up Today!

To learn about new eBook and print titles, professional development resources, and catalogs in the mail, sign up for our monthly e-mail newsletter at
http://www.goodyearbooks.com/newsletter/

For more information:

10200 Jefferson Blvd., Box 802, Culver City, CA 90232
Call: 800-421-4246 • Fax: 800-944-5432 (U.S. and Canada)
Call: 310-839-2436 • Fax: 310-839-2249 (International)

Copyright notice: ***Copying of the book or its parts for resale is prohibited.***

Good Year Books
Click here to find additional titles. www.goodyearbooks.com

THE WHOLE EARTH GEOGRAPHY BOOK

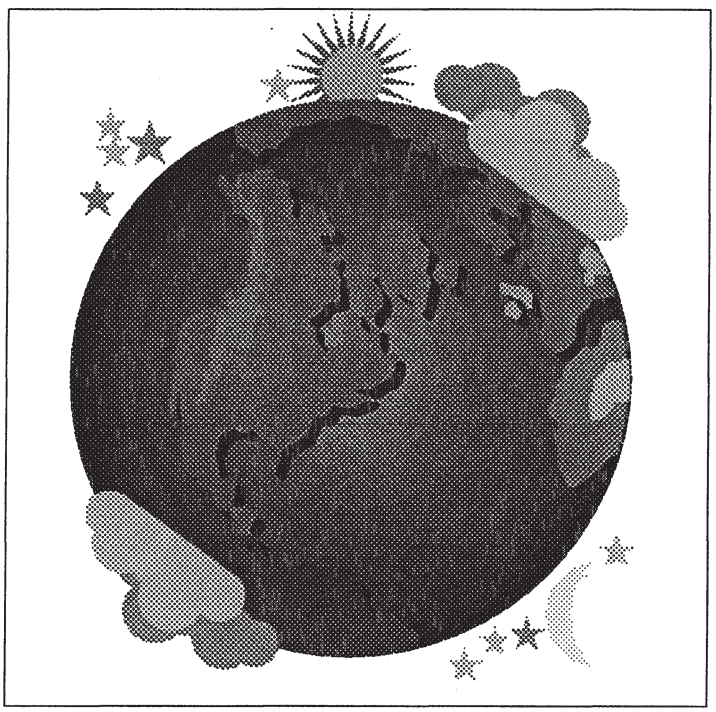

Anthony D. Fredericks

Illustrated by
Rebecca N. Fredericks

GOOD YEAR BOOKS

From 'The Whole Earth Geography Book'. Product code GDY233.
Good Year Books. (800) 421-4246. http://www.goodyearbooks.com/

From WHOLE EARTH GEOGRAPHY BOOK
http://www.goodyearbooks.com/c/product.html?record@TF43422

To Dave Dunn
For early mornings filled with hot chocolate, good conversation, and a puzzle or two!

GOOD YEAR BOOKS
are available for most basic curriculum subjects plus many enrichment areas. For more Good Year Books, contact your local bookseller or educational dealer. For a complete catalog with information about other Good Year Books, please write to:

Good Year Books
A Division of Social Studies School Service
10200 Jefferson Boulevard
Culver City, CA 90232-0802
www.goodyearbooks.com
(800) 421-4246

Copyright © 1990 Good Year Books
All Rights Reserved.
Printed in the United States of America.

ISBN 978-1-59647-349-2
Previous ISBN 0-673-38639-2

This publication is protected by copyright and permissions should be obtained from the publisher prior to any prohibited reproduction, storage in a retrieval system, or transmission in any form or by any means, electronic, mechanical, photocopying, recording, or likewise. Only portions of this book intended for classroom use may be reproduced without permission in writing from the publisher. For information regarding permission(s), write to Rights and Permissions Department.

From 'The Whole Earth Geography Book'. Product code GDY233.
Good Year Books. (800) 421-4246. http://www.goodyearbooks.com/

From WHOLE EARTH GEOGRAPHY BOOK
http://www.goodyearbooks.com/c/product.html?record@TF43422

Contents

Introduction v

Daily Problems
- U.S. Geography 1
- Map and Globe Skills 11
- World Geography 21

Extended Challenges 31

Answer Key 49

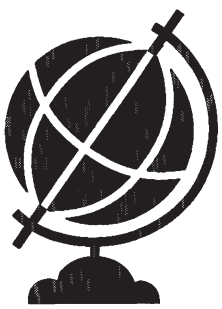

From 'The Whole Earth Geography Book'. Product code GDY233.
Good Year Books. (800) 421-4246. http://www.goodyearbooks.com/

From WHOLE EARTH GEOGRAPHY BOOK
http://www.goodyearbooks.com/c/product.html?record@TF43422

Daily Problems

★ U.S. Geography
Cards 1–64

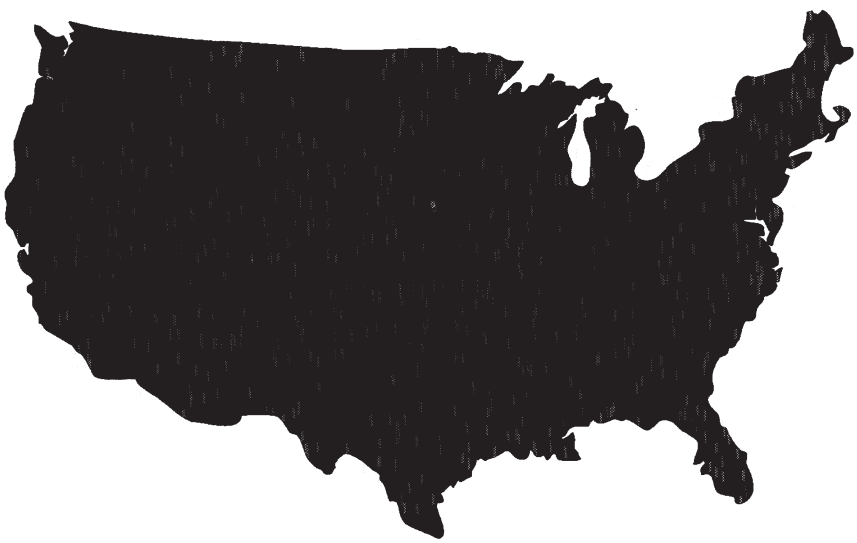

From *The Whole Earth Geography Book*, Copyright © 1990 Good Year Books.

From 'The Whole Earth Geography Book'. Product code GDY233.
Good Year Books. (800) 421-4246. http://www.goodyearbooks.com/

From WHOLE EARTH GEOGRAPHY BOOK
http://www.goodyearbooks.com/c/product.html?record@TF43422

★ U.S. Geography 1

Which of the following states does *not* touch California?

goneor niaraoz haut deanav

★ U.S. Geography 2

If you were in New Orleans and were facing west, what body of water would be on your left side?

★ U.S. Geography 3

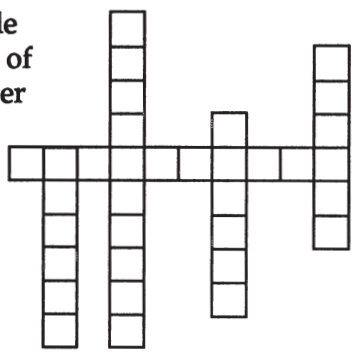

Fill in the puzzle with the names of states that border the Pacific Ocean.

★ U.S. Geography 4

In a list of the five largest states, which of the following would *not* belong?

salaka anoiairflc setax rekwnoy

★ U.S. Geography 5

Which three states lie completely above 45°N?

★ U.S. Geography 6

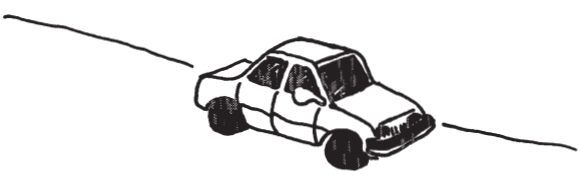

If Cynthia drives from the capital of North Dakota direct to the capital of Washington, how many states will she pass through?

★ U.S. Geography 7

The fiftieth state has a characteristic shared by no other state. What is it?

★ U.S. Geography 8

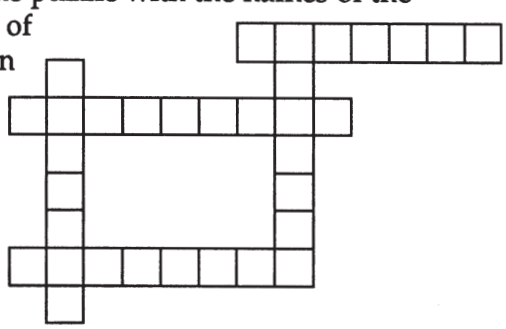

Fill in the puzzle with the names of the capitals of southern states.

From *The Whole Earth Geography Book*, Copyright © 1990 Good Year Books.

From 'The Whole Earth Geography Book'. Product code GDY233.
Good Year Books. (800) 421-4246. http://www.goodyearbooks.com/

From WHOLE EARTH GEOGRAPHY BOOK
http://www.goodyearbooks.com/c/product.html?record@TF43422

★ U.S. Geography 9

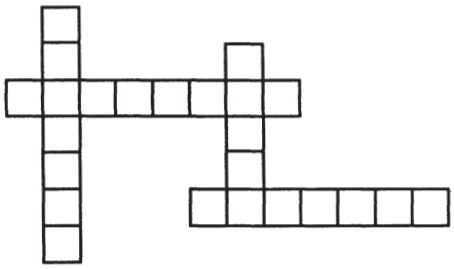

Fill in the puzzle with the names of states through which the Rocky Mountains run.

★ U.S. Geography 10

Which of the following states are in the Northeast?

netrovm hodai naemi nakssa

★ U.S. Geography 11

Henry left Cheyenne, Wyoming, and traveled 200 miles due east. He then traveled 200 miles due south. What state was he in then?

★ U.S. Geography 12

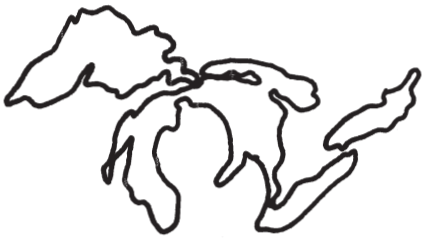

The largest of the Great Lakes touches three states. What are the names of those states?

★ U.S. Geography 13

Which of the following is an abbreviation for a state located in the Southwest?

MN PA AZ AL NC

★ U.S. Geography 14

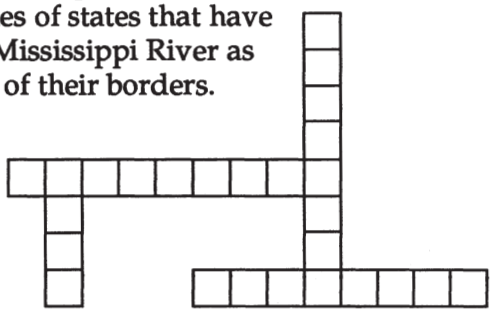

Fill in the puzzle with the names of states that have the Mississippi River as part of their borders.

★ U.S. Geography 15

I am the state with the largest area and the smallest population. Who am I?

★ U.S. Geography 16

Glenda and her family are traveling through a New England state known for its potatoes. What state are they visiting?

From *The Whole Earth Geography Book*, Copyright © 1990 Good Year Books.

From 'The Whole Earth Geography Book'. Product code GDY233.
Good Year Books. (800) 421-4246. http://www.goodyearbooks.com/

From WHOLE EARTH GEOGRAPHY BOOK
http://www.goodyearbooks.com/c/product.html?record@TF43422

★ U.S. Geography 17

I am the only state that does *not* have counties. Who am I?

★ U.S. Geography 18

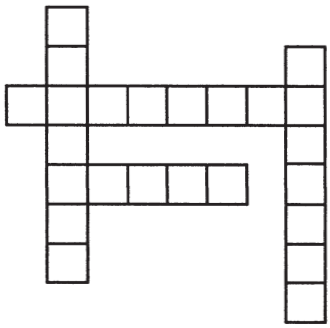

Fill in the puzzle with the names of states through which the Continental Divide passes.

★ U.S. Geography 19

The only point in the United States where four states meet is known as

_____.

★ U.S. Geography 20

The Colorado River passes through me. The Grand Canyon is within my borders. Mexico is my southern neighbor. What state am I?

★ U.S. Geography 21

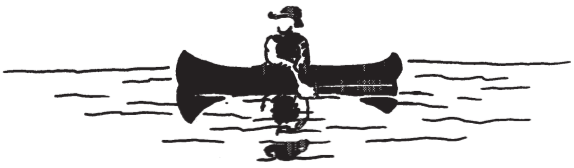

Carol traveled the length of the Rio Grande River. How many states does the river touch?

★ U.S. Geography 22

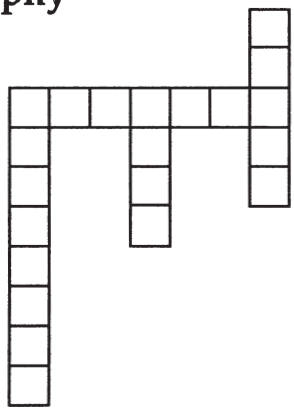

Fill in the puzzle with the names of states beginning with the letter *I*.

★ U.S. Geography 23

I am the only state split in two by a body of water. Who am I?

★ U.S. Geography 24

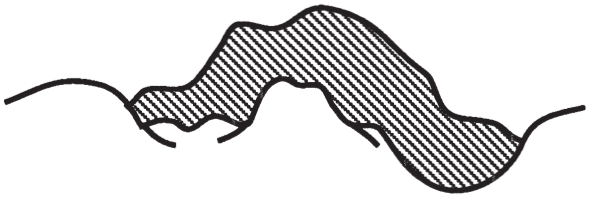

The Olympic Mountains, the Columbia River, and the Cascade Range are all part of my geography. What state am I?

From *The Whole Earth Geography Book*, Copyright © 1990 Good Year Books.

From 'The Whole Earth Geography Book'. Product code GDY233.
Good Year Books. (800) 421-4246. http://www.goodyearbooks.com/

From WHOLE EARTH GEOGRAPHY BOOK
http://www.goodyearbooks.com/c/product.html?record@TF43422

★ U.S. Geography 25

Put a T in front of each true statement and an F in front of each false statement.

_____ Chicago is the state capital of Illinois.
_____ The Missouri River forms part of the border of Kansas.
_____ Mt. Whitney is the highest mountain in the United States.
_____ New Hampshire is next to a foreign country.

★ U.S. Geography 26

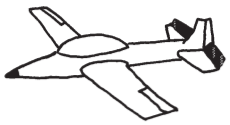

Taj lives in the largest city in northern California. His cousin Angela lives in a midwestern state, the capital of which is the last name of a U.S. president. If Taj flies directly to his cousin's home, which states will he pass over?

★ U.S. Geography 27

Which of the following deserts is in the United States?

Atacama
Mojave
Sahara
Gobi

★ U.S. Geography 28

Match the following by drawing lines from the items on the left to the corresponding items on the right.

state	Atlanta
city	Ohio
	New Jersey
	Helena
	Boston

★ U.S. Geography 29

Match the following by drawing lines from the items on the left to the corresponding items on the right.

Great Salt Lake	Arizona
Death Valley	California
Grand Canyon	Idaho
Snake River	Utah

★ U.S. Geography 30

I am the only national park in the state that has Santa Fe as its capital. Who am I?

★ U.S. Geography 31

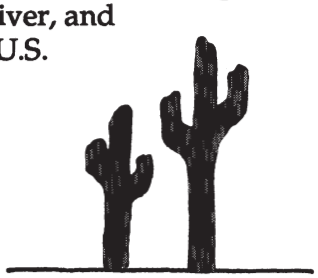

Carrie lives in a state that has a foreign country, a famous river, and the most populous U.S. state as parts of its border. What is the capital of Carrie's state?

★ U.S. Geography 32

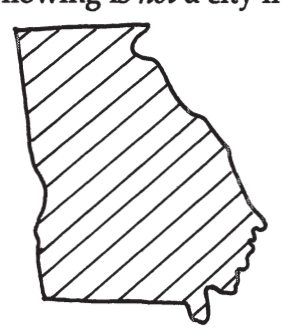

Which of the following is *not* a city in Georgia?

Athens
Miami
Atlanta
Columbus

From *The Whole Earth Geography Book*, Copyright © 1990 Good Year Books.

From 'The Whole Earth Geography Book'. Product code GDY233.
Good Year Books. (800) 421-4246. http://www.goodyearbooks.com/

From WHOLE EARTH GEOGRAPHY BOOK
http://www.goodyearbooks.com/c/product.html?record@TF43422

★ U.S. Geography 33

The geographical center of the United States is located in which state?

★ U.S. Geography 34

The Mississippi River forms part of the border of which states?

★ U.S. Geography 35

Which of the following states has a desert?

CA MN FL WA PA

★ U.S. Geography 36

Match the following by drawing lines from the items on the left to their corresponding items on the right.

Northeast	Arkansas
Southeast	Vermont
Midwest	Oregon
West	Illinois

★ U.S. Geography 37

I am the lowest place in the United States. Which state is located directly east of me?

★ U.S. Geography 38

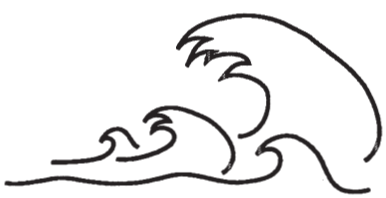

Which of the following states has the Atlantic Ocean as part of its border?

angiiirv torvnme nghiaicm aaaambl

★ U.S. Geography 39

Which two states have four 90° corners?

★ U.S. Geography 40

Molly lives in a state that has a large river, a great lake, and the "Dairy State" as parts of its border. What is the largest city in Molly's state?

From *The Whole Earth Geography Book*, Copyright © 1990 Good Year Books.

From 'The Whole Earth Geography Book'. Product code GDY233.
Good Year Books. (800) 421-4246. http://www.goodyearbooks.com/

From WHOLE EARTH GEOGRAPHY BOOK
http://www.goodyearbooks.com/c/product.html?record@TF43422

★ U.S. Geography 41

Which of the following states does *not* have Canada as part of its border?

oaihd aadinin torvnme aanmnto

★ U.S. Geography 42

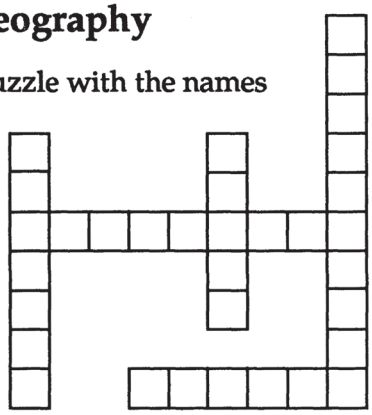

Fill in the puzzle with the names of the five largest states.

★ U.S. Geography 43

The Missouri River forms part of my boundary. The Mississippi River forms another part of my boundary. South Dakota forms another part of my boundary. What state am I?

★ U.S. Geography 44

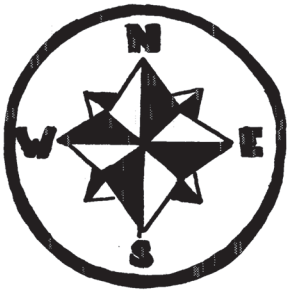

Which states have compass terms in their names?

★ U.S. Geography 45

This state borders a foreign country, but does *not* border another state. Which state is it?

★ U.S. Geography 46

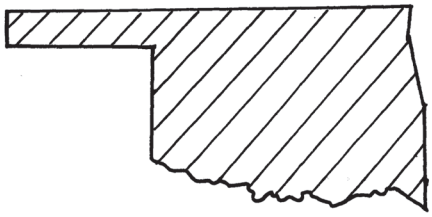

Which of the following states does *not* have Oklahoma as part of its border?

sxtae iusirosm ssaank giownmy

★ U.S. Geography 47

Hawaii is to island as Florida is to _____.

North is to Carolina as *West* is to _____.

Grand Canyon is to Arizona as Yellowstone is to _____..

★ U.S. Geography 48

Tara lives in a state that has the same name as the longest river in the United States. What is the capital of the state directly to the east of Tara's state?

From *The Whole Earth Geography Book*, Copyright © 1990 Good Year Books.

From 'The Whole Earth Geography Book'. Product code GDY233.
Good Year Books. (800) 421-4246. http://www.goodyearbooks.com/