RAND McNALLY

Classroom

Atlas

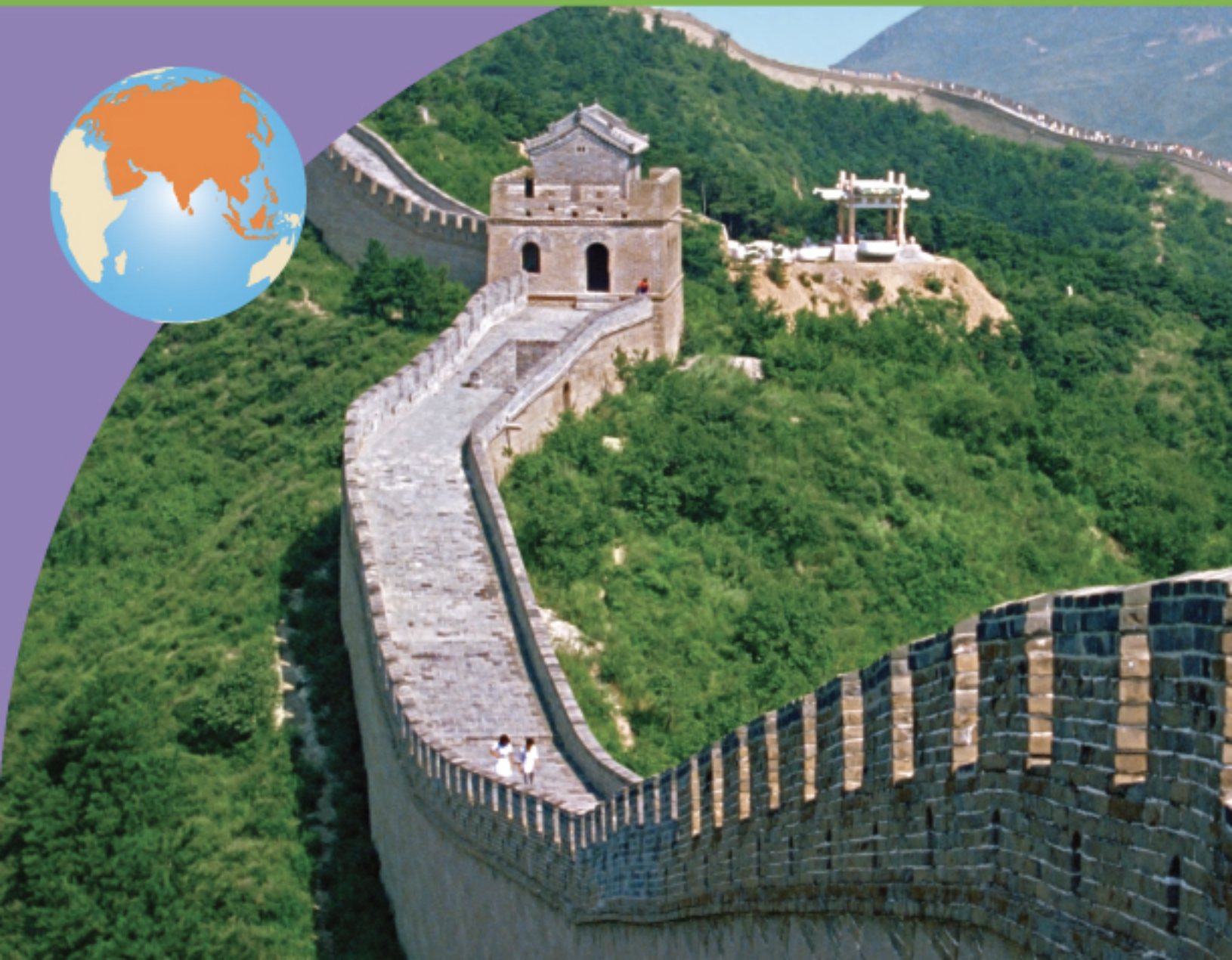

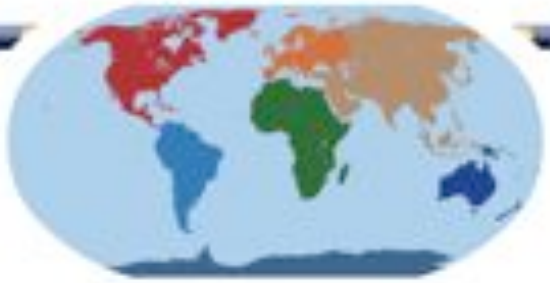

Table of Contents

How To Use the Atlas 4–6
Legend for Physical and Political Maps 7
Geographical Terms 8–9

The World 10–27
World Physical Map 10–11
World Political Map 12–13
World Climates 14–15
World Environments 16–17
World Population Density 18–19
World Economic Activities 20–21
World Energy 22–23
Plate Tectonics 24–25
World Time Zones 26–27

North America 28–67
Introduction 28–29
Physical Map 30
Political Map 31
Thematic maps 32–35

The United States 36–55
Physical Map 36–37
Political Map 38–39
Alaska and Hawaii Physical Maps 40
Thematic maps 41–44
United States Regions 45–55

Canada 56–61
Physical Map 56–57
Political Map 58–59
Thematic maps 60–61

Mexico and Middle America 62–67
Physical Map 62–63
Political Map 64–65
Thematic maps 66–67

South America 68–73
Introduction 68–69
Physical Map 70
Political Map 71
Thematic maps 72–73

Europe 74–83
Introduction 74–75
Physical Map 76–77
Political Map 78–79
Thematic maps 80–83

Africa 84–91
Introduction 84–85
Physical Map 86
Political Map 87
Thematic maps 88–91

Asia 92–107
Introduction 92–93
Physical Map 94–95
Political Map 96–97
Middle East/Israel Political Maps 98–99
Northern Eurasia Political Map 100–101
China, Mongolia, Japan and Korea
Political Map 102–103
Thematic maps 104–107

Australia and Oceania 108–115
Introduction 108–109
Physical Map 110
Political Map 111
Thematic maps 112–113
Oceania Political Map 114–115

Antarctica 116–118
Introduction 116–117
Physical Map 118

Thematic Content Index 119

Index 120–128

World Facts and Comparisons . . . . . Inside covers

Continent Facts . . . . . Back cover

Geographical Terms

The large illustration to the right is a view of an imaginary place. It shows many of Earth's different types of landforms, bodies of water, and political features. The following vocabulary list defines many of the features on the map.*

See if you can find an example of each feature on the maps in the atlas.

Archipelago:
A group of islands.

Canyon:
A deep, narrow valley with high, steep sides.

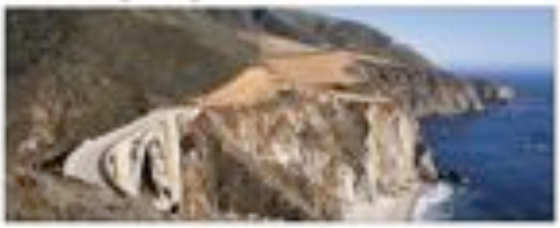

Coast:
Land along a large lake, a sea, or an ocean.

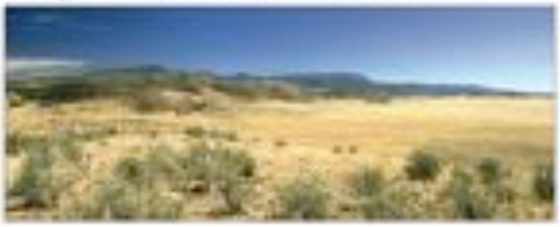

Desert:
A large land area that receives very little rainfall.

Forest:
A large area covered with trees.

Gulf:
A large part of an ocean or a sea that lies within a curved coastline. A gulf is larger than a bay.

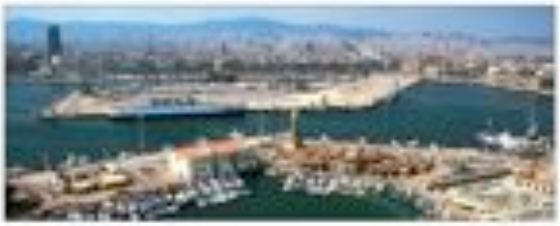

Harbor:
A sheltered body of water where ships can safely anchor.

Hill:
A small area of land that is higher than the land around it.

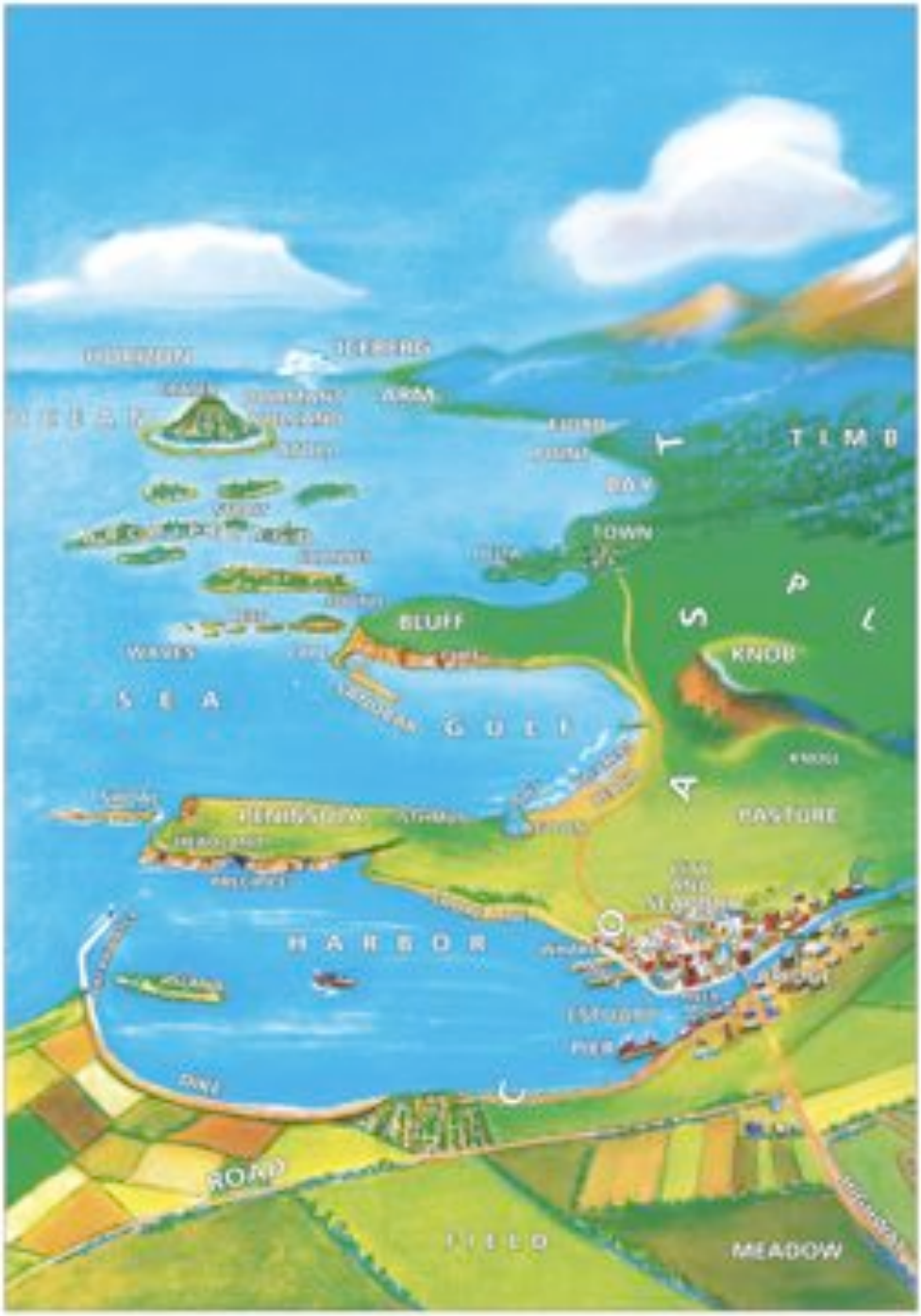

Island:
A piece of land that is surrounded by water.

Isthmus:
A narrow piece of land that joins two larger areas of land.

Lake:
A body of water completely surrounded by land.

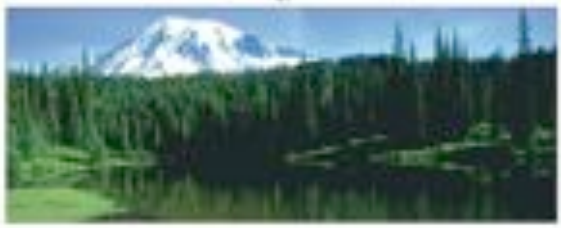

Mountain:
Land that rises much higher than the land around it.

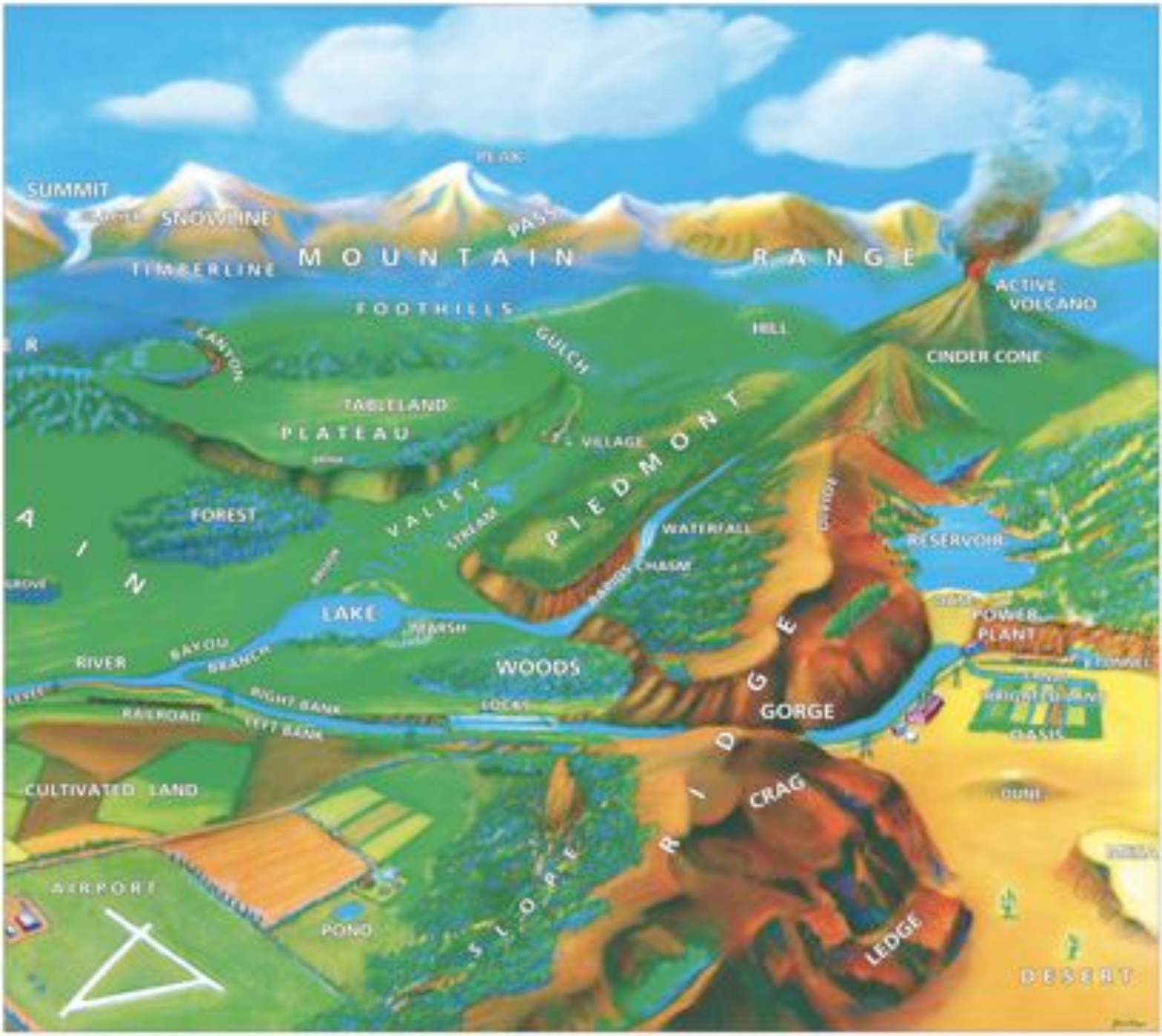

** The Rand McNally Geographical Terms Desk Map (order number 005-13156-1) includes definitions for all of the terms that appear on the map illustration.*

Mountain range:
A row of mountains that are joined together.

Ocean:
One of Earth's largest bodies of water.

Plain:
A large, flat land area.

Plateau:
A large area of land where the highest elevation is generally the same. A plateau may have deep valleys.

River:
A body of fresh water that flows from higher to lower land. A river usually flows into another river, a lake, a sea, or an ocean.

Sea:
A large body of salt water nearly or partly surrounded by land. A sea is much smaller than an ocean.

Valley:
Lower land between hills or mountains.

World Population Density Map

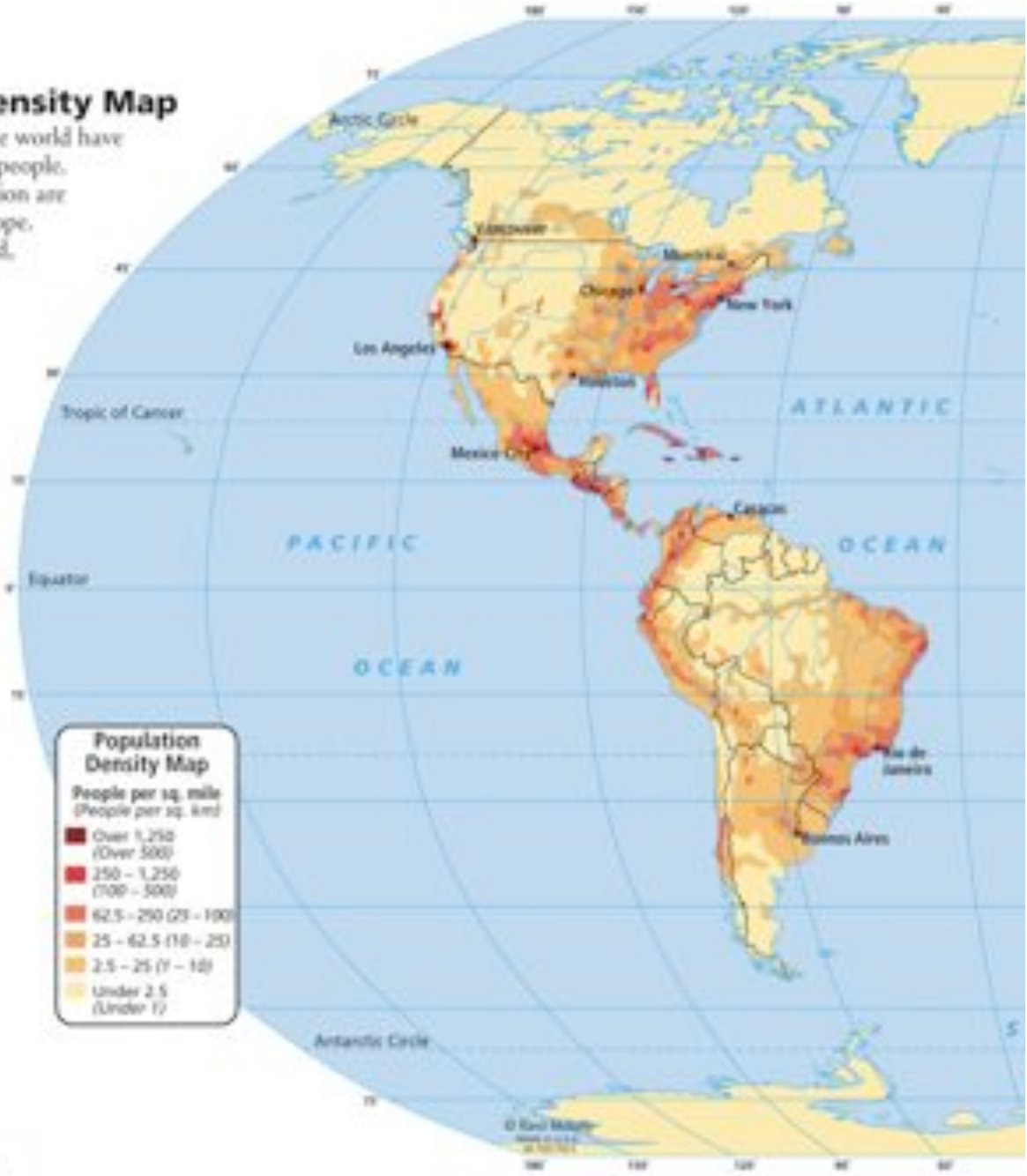

This map shows which parts of the world have many people and which have few people. The largest areas of dense population are in East Asia, South Asia, and Europe. Vast areas of the world are too cold, too dry, or too mountainous for dense population.

Children Around the World

North America

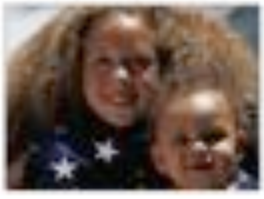

North America

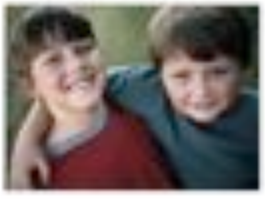

Middle America

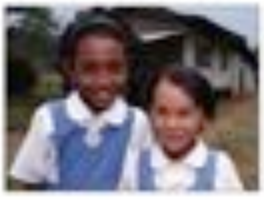

South America

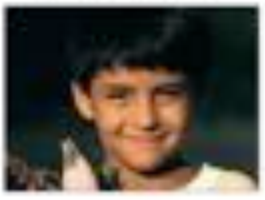

Europe

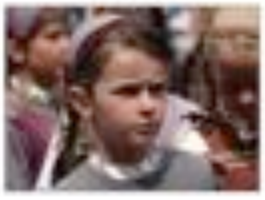

World Population Growth

For most of human history, the world's population grew very slowly. About 250 years ago, it began to grow faster as people learned to control illnesses. Now people in many parts of the world are having smaller families, and the rate of growth may be slowing down.

ARCTIC OCEAN
Arctic Circle
Stockholm
Moscow
Yekaterinburg
Paris
Madrid
Rome
Athens
Cairo
Tehran
Beijing
Tokyo
PACIFIC
Tropic of Cancer
Mumbai (Bombay)
Bangkok
OCEAN
Equator
Nairobi
Jakarta
INDIAN
Tropic of Capricorn
Johannesburg
OCEAN
Sydney
Melbourne
OUTHERN OCEAN
Antarctic Circle

Africa

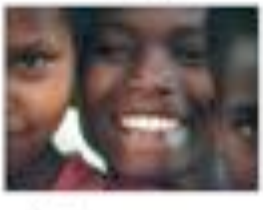

Middle East

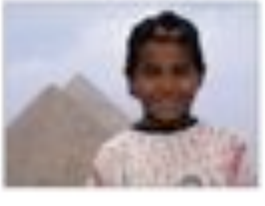

Asia

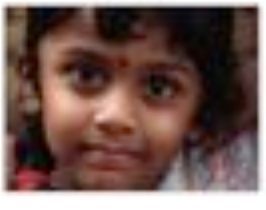

Asia

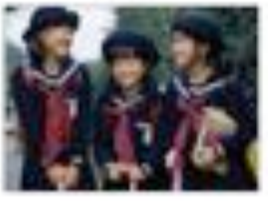

Australia

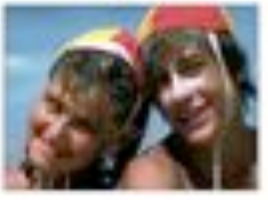

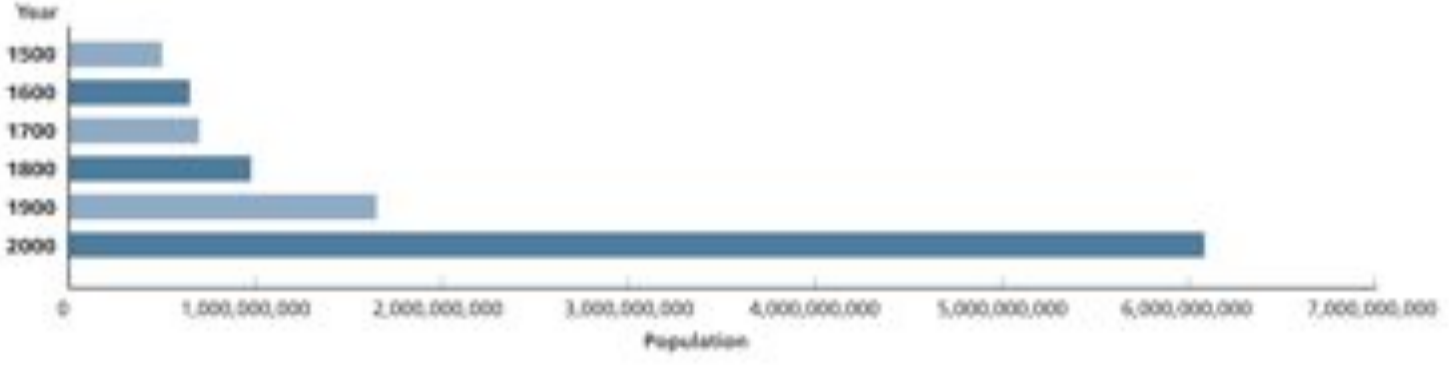

North America

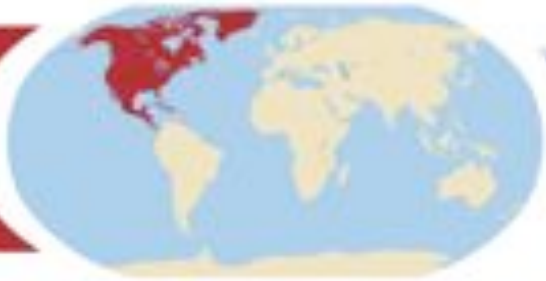

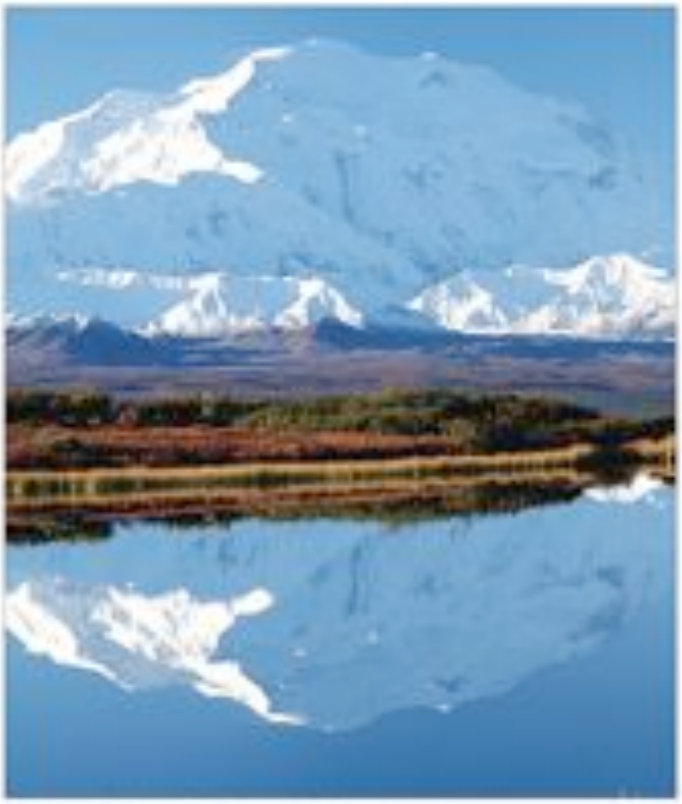

Mt. McKinley, Alaska, United States

North America is the third-largest continent. About 506,000,000 people live there.

It stretches 5,400 miles (8,700 kilometers) from northern Canada to the Panama-Colombia border.

Three countries—Canada, the United States, and Mexico—make up most of North America. The Caribbean island countries, the countries of Central America, and the island of Greenland make up the rest of the continent.

Central America is a region within North America. It is made up of the countries of Belize, Guatemala, Honduras, El Salvador, Nicaragua, Costa Rica, and Panama.

Central America is part of a larger region of North America called Middle America. This region consists of Central America, Mexico, and the Caribbean countries.

Generally, the people of North America have used its rich natural resources to great advantage. But not everyone has benefited. There are people throughout the continent who struggle with poverty, particularly in Central America and some Caribbean countries.

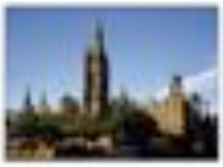

Parliament Hill, Ottawa, Ontario, Canada

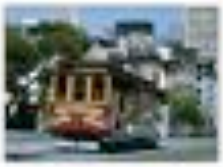

San Francisco, California, United States

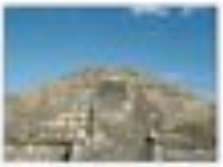

Pyramid of the Sun, Mexico

Did You Know?

Greenland, which is part of North America, is the largest island in the world.

A Historical Look At North America

About 20,000 years ago

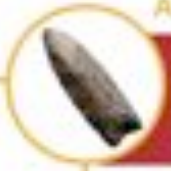

First inhabitants of North America may have arrived from Asia across a land bridge that has since disappeared.

About 5000 B.C.

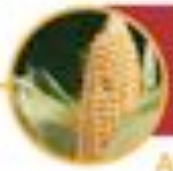

Corn (maize) is first cultivated in Middle America.

About 1200–1500 A.D.

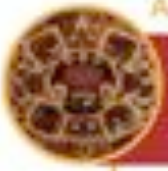

Aztec civilization is dominant in Mexico.

About 1500

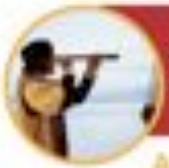

Europeans explore North America.

Urbanization in North America

In the late nineteenth century and early twentieth century, many new factories were built in the United States and Canada. People moved from farms to cities to take jobs in factories and offices. They were joined by immigrants from many countries. After World War II, many people in cities moved to suburbs, and urbanized areas began to grow together, especially along the East Coast between Boston and Washington, D.C. Now people in Mexico are moving to cities and to suburbs. Some of them cannot find steady jobs, and the cities have trouble providing water, sewers, and schools for the rapidly growing populations.

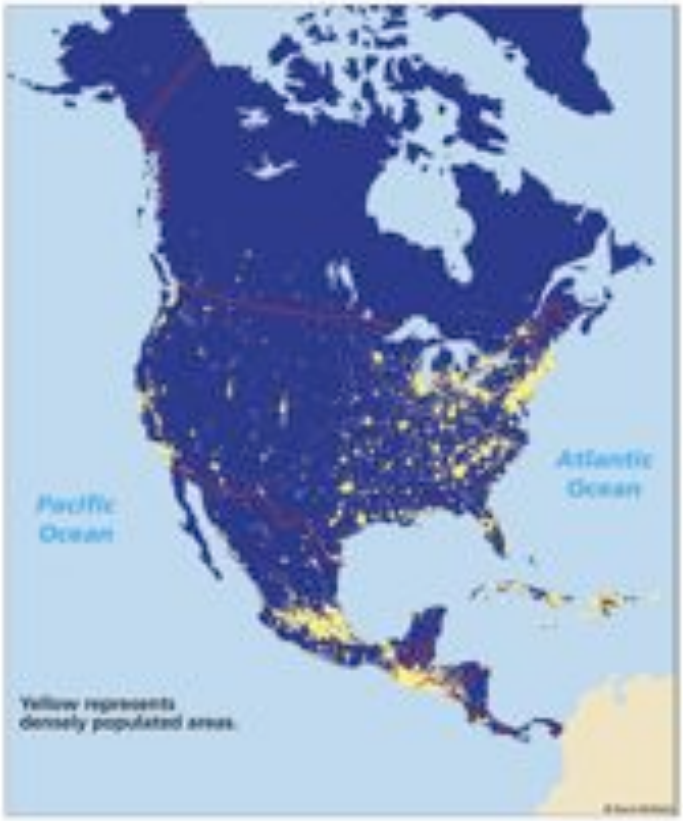

Rising Urban Population
Urban population as a percentage of total population, 1900-2000

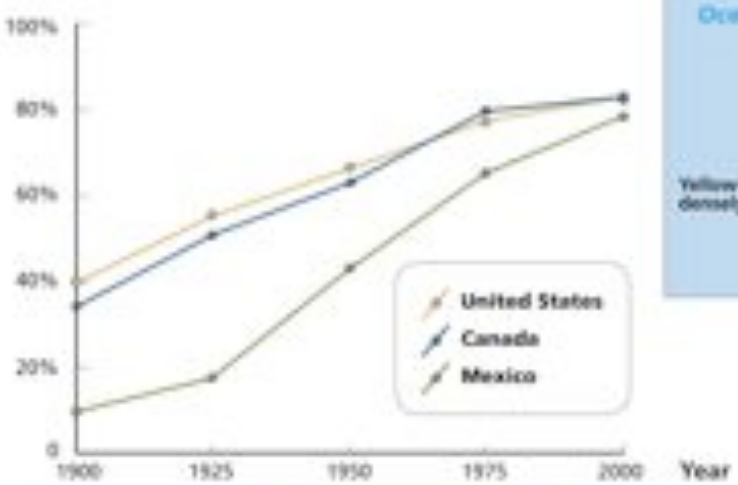

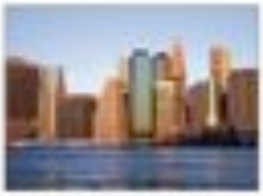
New York City, the largest city in the United States

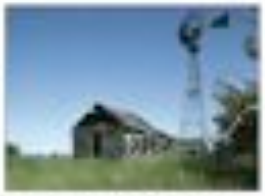
An abandoned farm on the Great Plains

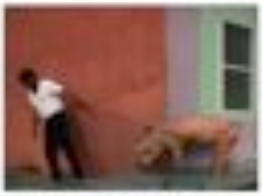
A village scene in Mexico

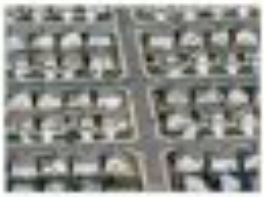
Suburban sprawl in Colorado

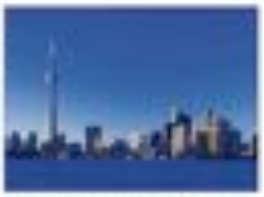
Toronto, the largest city in Canada

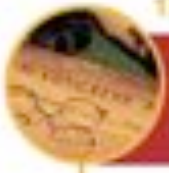

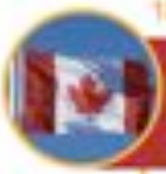

1776
The United States declares independence.

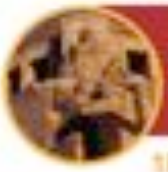

1867
Canada forms a confederation of four provinces.

Mexico becomes independent.
1820

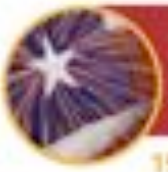
The United States celebrates its 200th birthday.
1976

South America

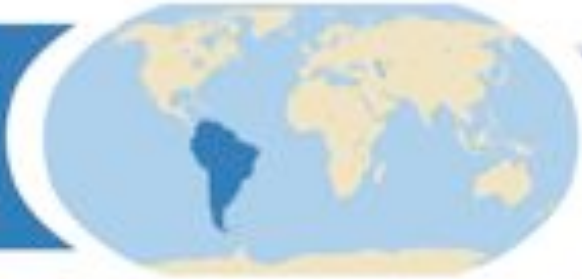

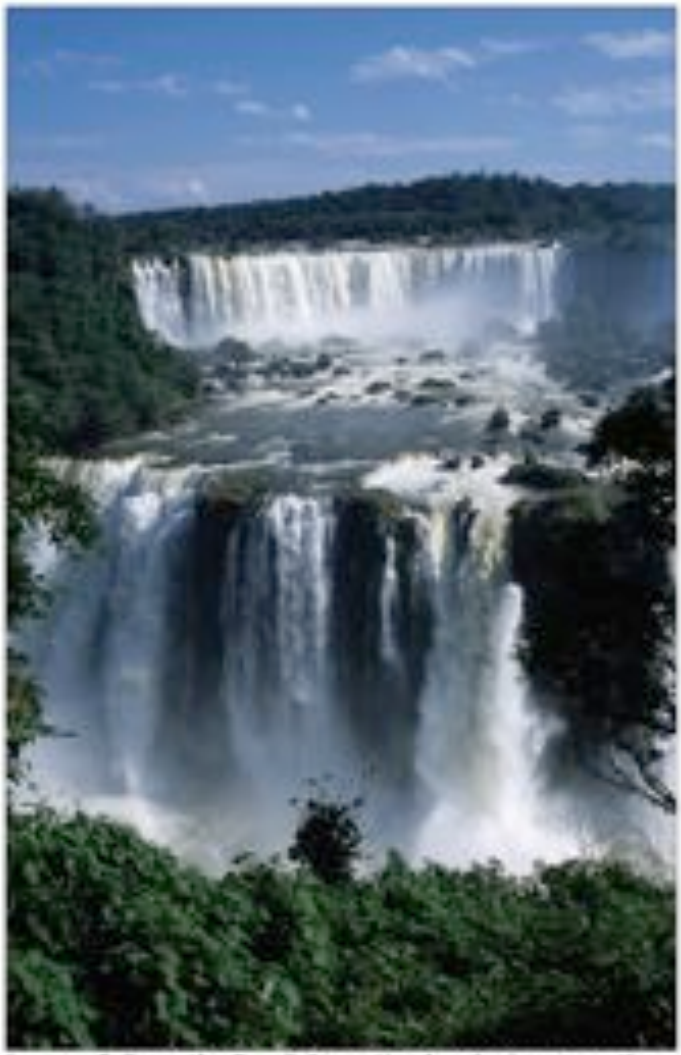

Iguassu Falls on the Brazil-Argentina border is among the most spectacular sights in South America.

South America is a continent of extremes. The Andes Mountains stretch 4,500 miles (7,200 kilometers) from north to south. They form the longest mountain chain in the world. Lake Titicaca, on the Peru-Bolivia border, is the highest lake in the world used for transportation. Arica, Chile, experienced the longest dry period ever recorded: No rain fell there for more than 14 years!

The Amazon River has the greatest volume of water of any river in the world. The Amazon discharges so much water into the Atlantic that it changes the color of the ocean's water for more than 100 miles (160 kilometers) off the shore.

Most South Americans live in cities that are major ports or are near major ports. São Paulo and Rio de Janeiro, Brazil, and Buenos Aires, Argentina, are among the world's largest cities. Altogether, almost 367 million people live in South America.

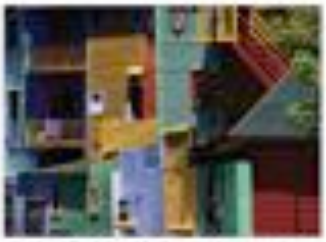

Colorful buildings in Buenos Aires, Argentina

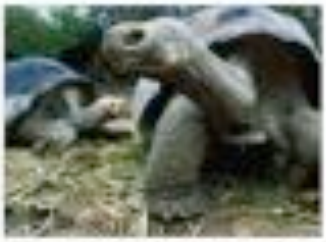

Giant tortoises on Ecuador's Galapagos Islands

A Historical Look At South America

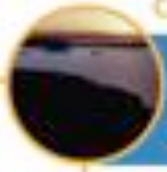

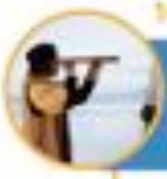

Circa A.D. 600

Tiahuanaco civilization prospers along the shore of Lake Titicaca.

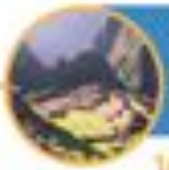

1498

Christopher Columbus reaches the Orinoco River.

The Incan Empire controls the Andes and the Pacific Coast.

1438–1535

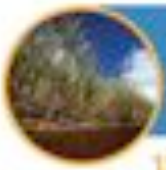

The Portuguese establish sugar plantations in Brazil.

1530s

Rain Forests

A rain forest is a dense forest that receives at least 100 inches (250 centimeters) of rain a year. The Amazon rain forest is rich in plant and animal life, and new species are discovered almost daily. Scientists have learned that many of the plants can be used to produce life-saving drugs.

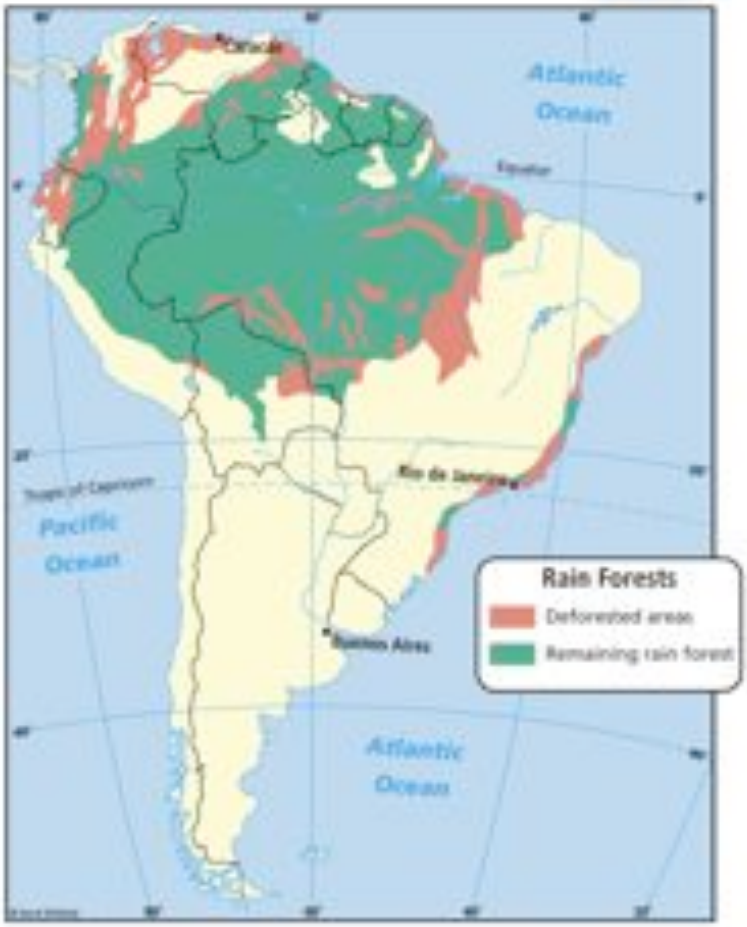

However, the rain forest is disappearing. It once covered more than 2.7 million square miles (7 million square kilometers). Through a process called deforestation, more than 12% of the rain forest has been cleared for farming, mining, and grazing.

Did You Know?

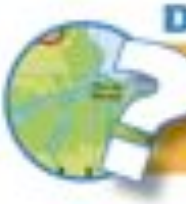

The Amazon River in South America is longer than any other river in the world except the Nile River in Africa.

Sights of the Andes Mountains

More than 40 peaks in the Andes rise 20,000 feet (6,000 meters) or higher. Mining is important in the Andes, and tourism is a growing industry.

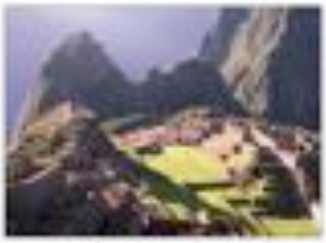

The ancient Incan city of Machu Picchu, Peru

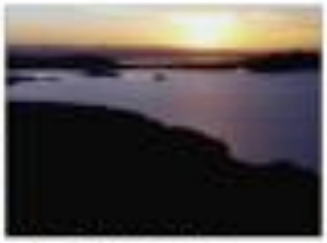

Lake Titicaca on the Peru-Bolivia border

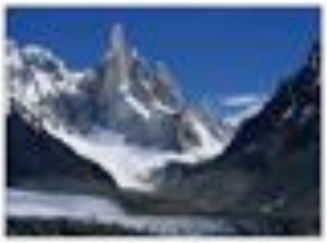

A jagged peak along the Argentina-Chile border

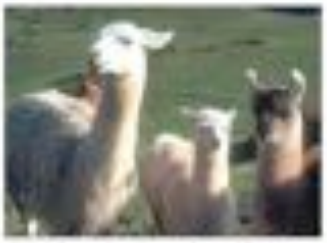

The South American llama, a relative of the camel

1580

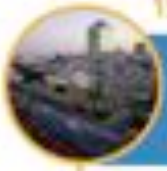

Spaniards found the city of Buenos Aires in Argentina.

1770s

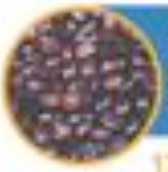

The first coffee plantations are established in Brazil.

1997

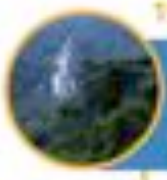

Brazil establishes the world's largest rain forest reserve.

2004

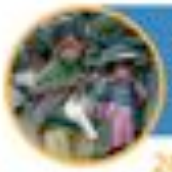

South America's population reaches 350 million.

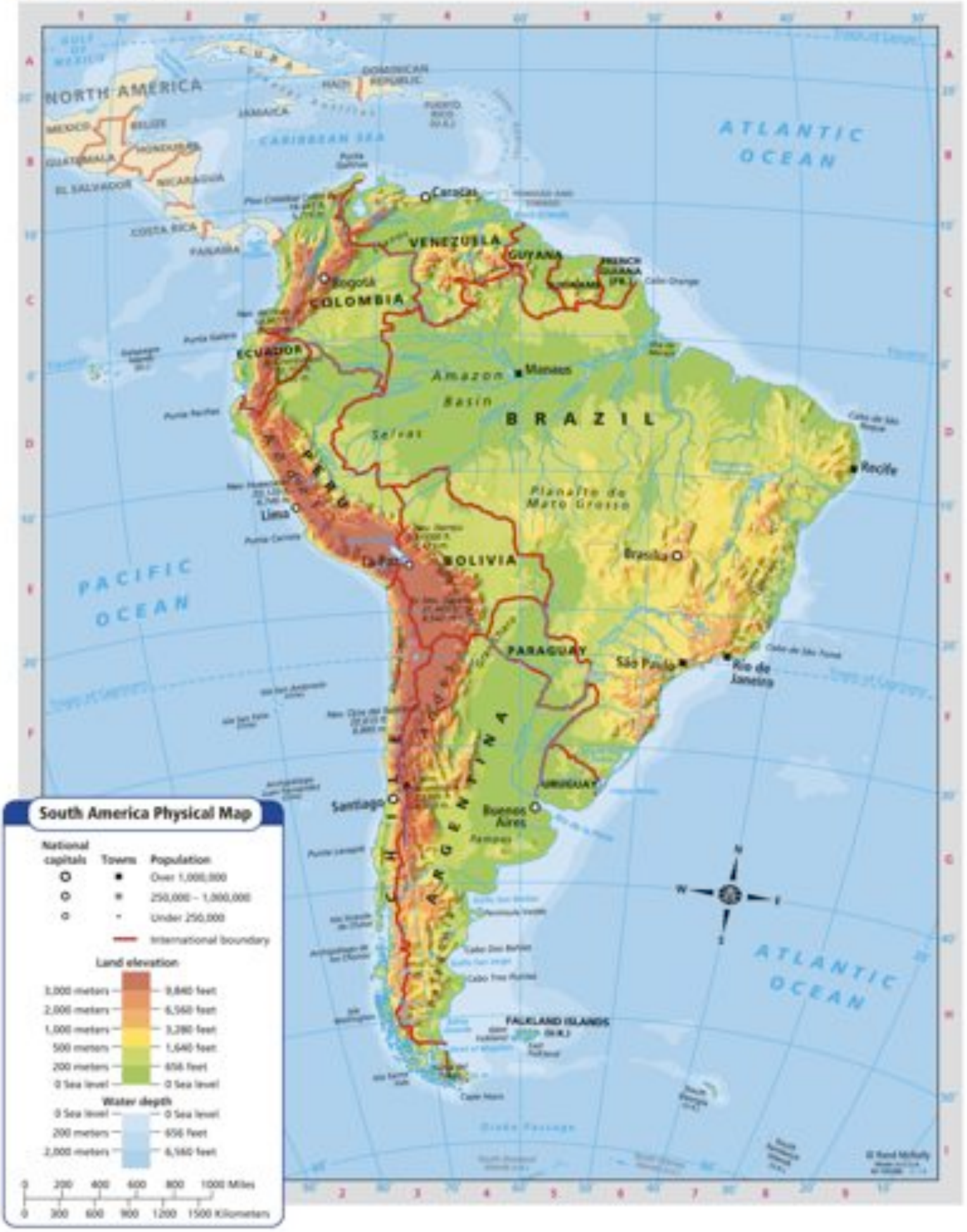
South America Physical Map
National capitals
Towns
Population
Over 1,000,000
250,000 – 1,000,000
Under 250,000
International boundary
Land elevation
3,000 meters
9,840 feet
2,000 meters
6,560 feet
1,000 meters
3,280 feet
500 meters
1,640 feet
200 meters
656 feet
0 Sea level
0 Sea level
Water depth
0 Sea level
0 Sea level
200 meters
656 feet
2,000 meters
6,560 feet
0 200 400 600 800 1000 Miles
0 300 600 900 1200 1500 Kilometers
NORTH AMERICA
GULF OF MEXICO
CUBA
HAITI
DOMINICAN REPUBLIC
JAMAICA
PUERTO RICO (U.S.)
CARIBBEAN SEA
MEXICO
BELIZE
GUATEMALA
HONDURAS
EL SALVADOR
NICARAGUA
COSTA RICA
PANAMA
ATLANTIC OCEAN
Caracas
VENEZUELA
GUYANA
SURINAME
FRENCH GUIANA (FR.)
Bogotá
COLOMBIA
ECUADOR
Amazon Basin
Manaus
BRAZIL
Selvas
Recife
Planalto de Mato Grosso
PERU
Lima
PACIFIC OCEAN
La Paz
BOLIVIA
Brasília
PARAGUAY
São Paulo
Rio de Janeiro
URUGUAY
Santiago
Buenos Aires
Pampas
FALKLAND ISLANDS (U.K.)
ATLANTIC OCEAN

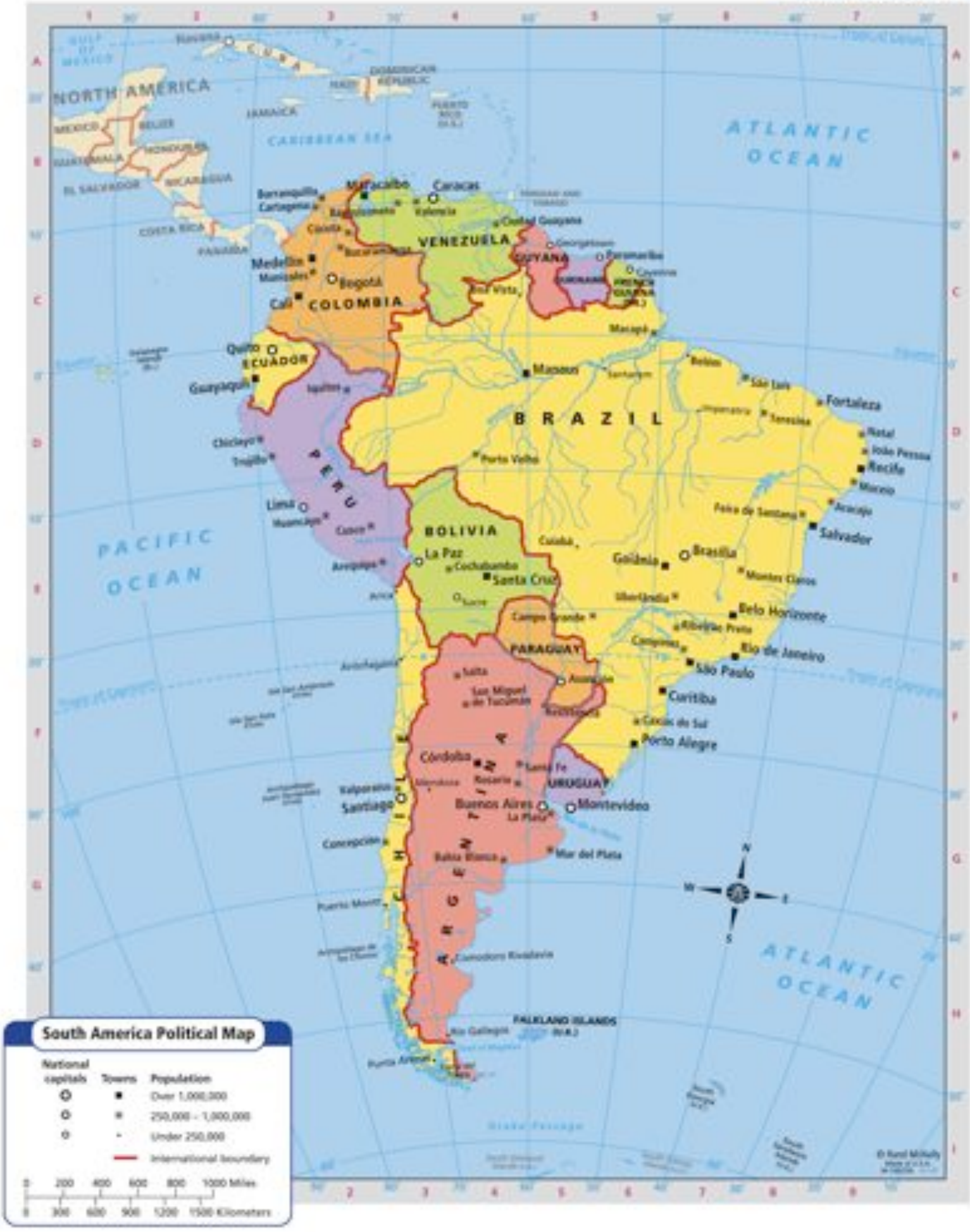

South America Political Map

National capitals	Towns	Population
	■	Over 1,000,000
	●	250,000 – 1,000,000
	•	Under 250,000
	—	International boundary

0 200 400 600 800 1000 Miles

0 300 600 900 1200 1500 Kilometers

TEACHING RESOURCES

SOUTH AMERICA
Physical and Political Maps

ACTIVITY 19

Geography Standards

4. The physical and human characteristics of places
9. Characteristics and distribution of human populations on Earth's surface

Critical Thinking Skills

Predicting and checking, comparing and contrasting, drawing conclusions

Student Products

- Bar graph showing populations of South American cities
- "Save the Rain Forest" tee shirt designs

Answers

1. Brazil; Brasília
2. Venezuela, Colombia, Ecuador, Peru, Bolivia, Chile, Argentina
3. Paraguay and Bolivia
4. Santiago; São Paulo, because you wouldn't have to cross the Andes
5. Lima, Peru
6. Ecuador
7. Possible answers: South America extends farther south than any other continent, excluding Antarctica; the world is round.

For Fun! This activity tests students' knowledge of location and characteristics of cities. Have students disprove the statements by comparing the locations of the cities on the South America physical and political maps. The traveler has La Paz confused with Rio de Janeiro. Montevideo is not located in a rain forest.

Introducing the Activity

Have students read the South America Introduction on pages 68–69. Ask them to relate each photograph and time line entry to a location on the physical or political maps on pages 70–71.

Discuss the causes and effects of the disappearance of the Amazon rain forest (causes: deforestation due to mining, farming, and building; effects: loss of habitat for animals, destruction of plants that provide life-saving drugs) Have students work in groups to design tee shirts urging people to save the rain forest. You might have a contest to choose the best design.

Cross-Curricular Connection: Math

Have students consult an almanac or other reference to find current population figures for major cities in South America. Then have them create a bar graph comparing the populations.

Extension

Have students find out how many South American cities rank among the world's 50 largest cities.

Assessment

Divide students into groups of three. In each group, two of the students should prepare erroneous statements about South American geography. The other should prepare a true statement. Then have each group challenge the rest of the class to find out which member is telling the truth.

Optional Materials Activity: Rand McNally M.A.P. World Desk Map

Have students trace the Amazon River and all its tributaries on the World Desk Map. Ask them to compare the area drained by this system with the area drained by the Mississippi River system in the United States.

For Sample Only- Duplication for Classroom Use Only

Name _____ Date _____

SOUTH AMERICA
Physical and Political Maps

ACTIVITY 19

Use the maps on pages 70–71 to answer these questions.

1. What is South America's largest country in land area? _____

What is the capital of that country? _____

2. Name the countries you would visit if you traveled along the entire length of the Andes Mountains.

_____

_____

3. Which two countries in South America are landlocked, or surrounded by other countries instead of having a coastline?

_____

4. Which city is closer to Buenos Aires, Argentina (G-5) — Santiago, Chile (G-3) or São Paulo, Brazil (F-6)?

_____

If you were traveling by car from Buenos Aires, which city would be easier to reach? Why?

_____

_____

5. Look at the World Time Zone Map on pages 26–27. Which of the following cities in South America is in the same time zone as Montreal, Quebec, in Canada — Rio de Janeiro, Brazil; Lima, Peru; or Caracas, Venezuela?

_____

6. Locate the Galapagos Islands (D-1) on the physical map on page 70. To what country do they belong?

_____

7. Look at the World Physical Map on pages 10–11. Locate Cape Horn at the southern tip of South America. What could you discover about the Earth by sailing straight west from Cape Horn?

_____

_____

For Sample Only- Duplication for Classroom Use Only

For Fun!

You and your aunt are chatting with another traveler while waiting for your flight at the airport. The traveler says, "I just returned from South America. La Paz is fabulous. It has some of the world's best beaches! I love Rio de Janeiro. It's high in the Andes and only a short distance from Lake Titicaca. Montevideo is my favorite city. I really like the rain forest environment." Your aunt seems impressed, but you doubt that the traveler ever went to South America. Why?